Name_____

Fall Numbers: Greatest to Least

Put the numbers in order from greatest to least.

12, 23, 10, 34, 56, 29

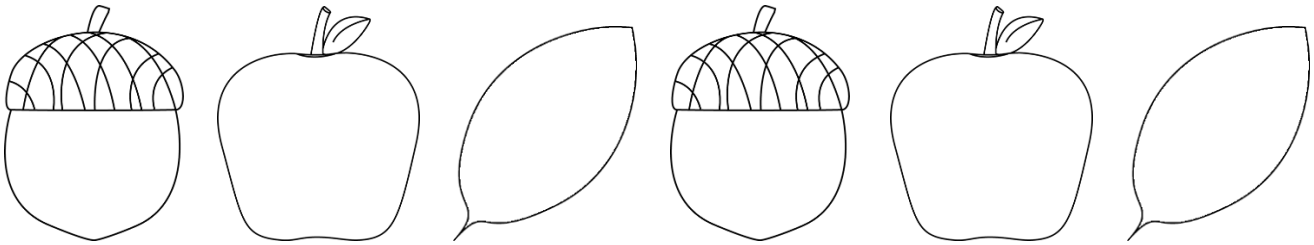

41, 18, 66, 9, 35, 11

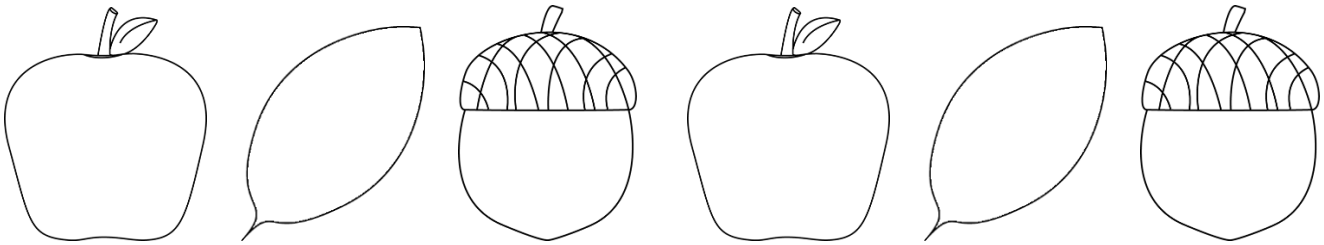

22, 5, 20, 43, 49, 24

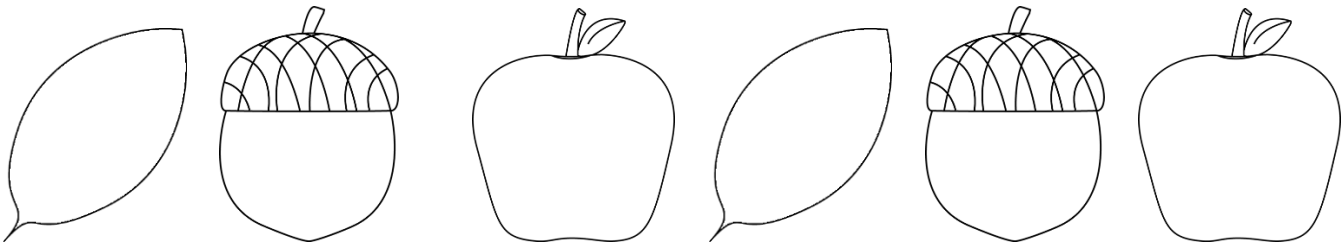

12, 43, 46, 58, 39, 3

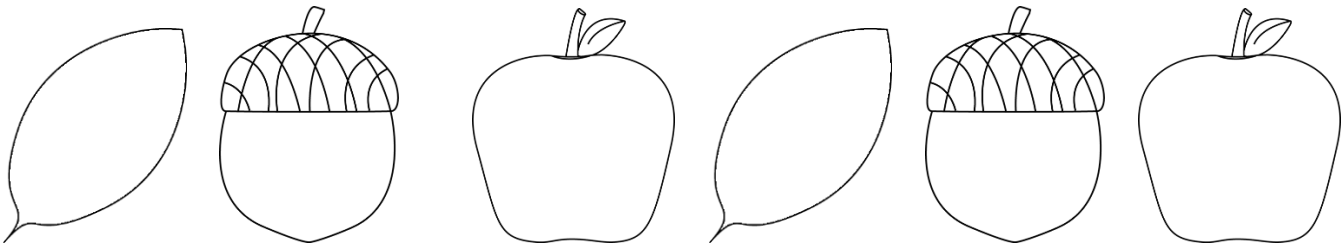

Squatchead TEACHERS
WE are TEACHERS
www.weareteachers.com

Name_____

Fall Numbers: Least to Greatest

Put the numbers in order from least to greatest.

38, 7, 16, 39, 2, 54

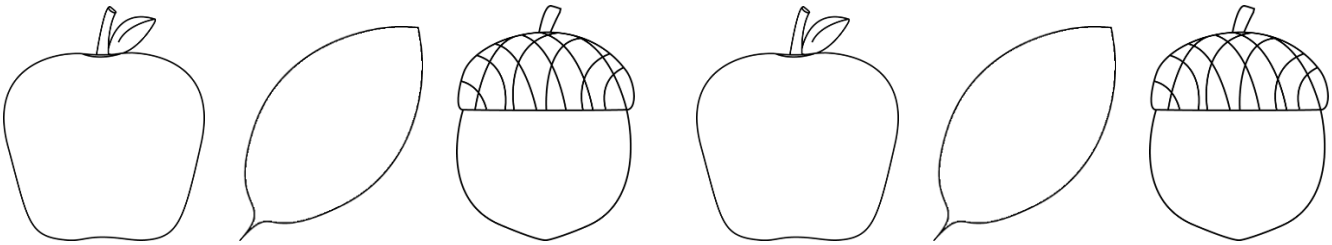

16, 24, 3, 19, 58, 11

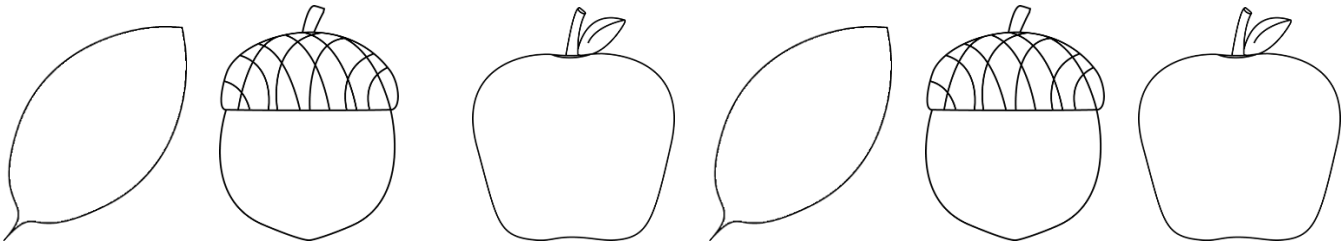

10, 17, 1, 54, 16, 37

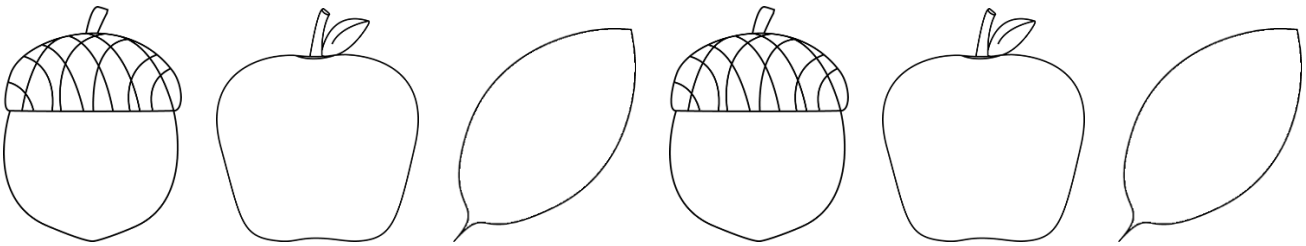

17, 28, 41, 19, 5, 3

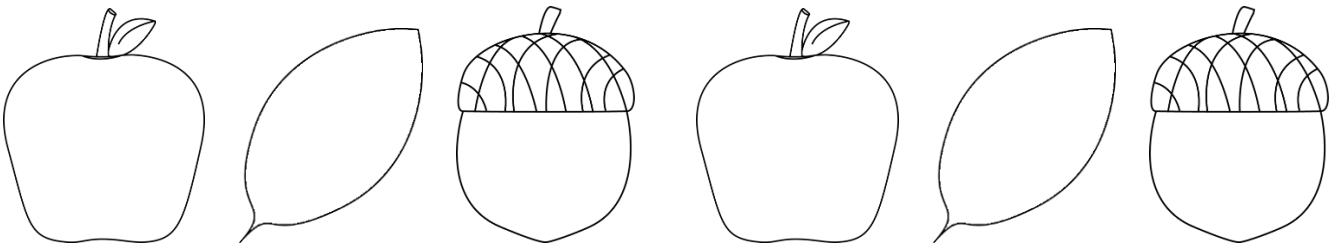

Squarehead TEACHERS
WE are TEACHERS
www.weareteachers.com

Name_____

Fall Numbers

Put the numbers in order from _____ to _____.

____, ____, ____, ____, ____, ____

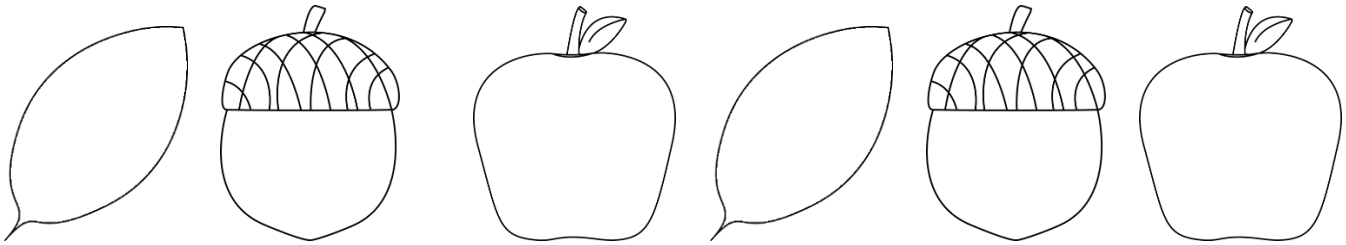

____, ____, ____, ____, ____, ____

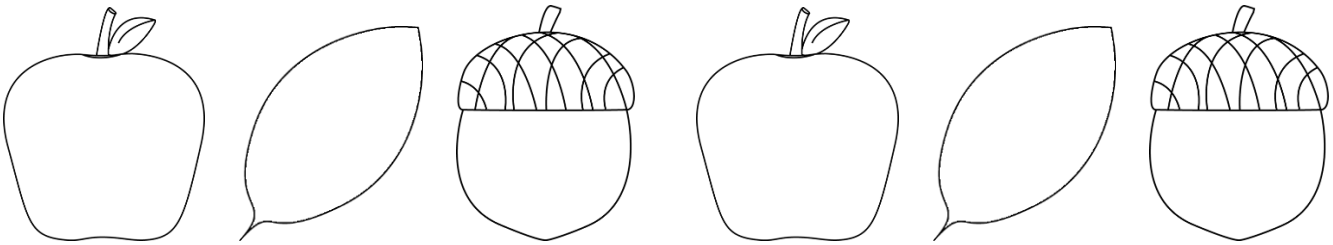

____, ____, ____, ____, ____, ____

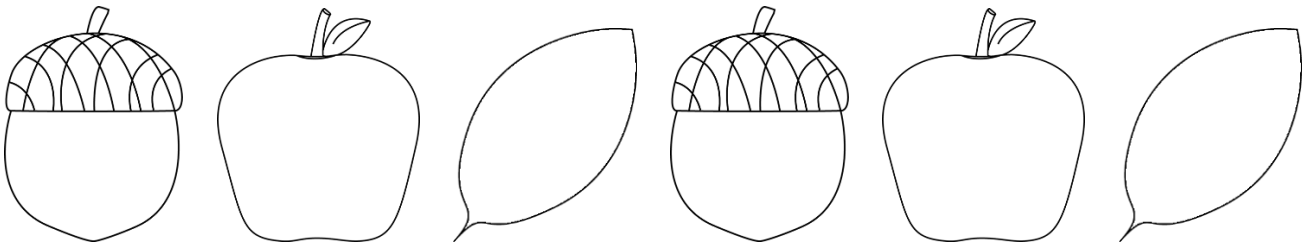

____, ____, ____, ____, ____, ____

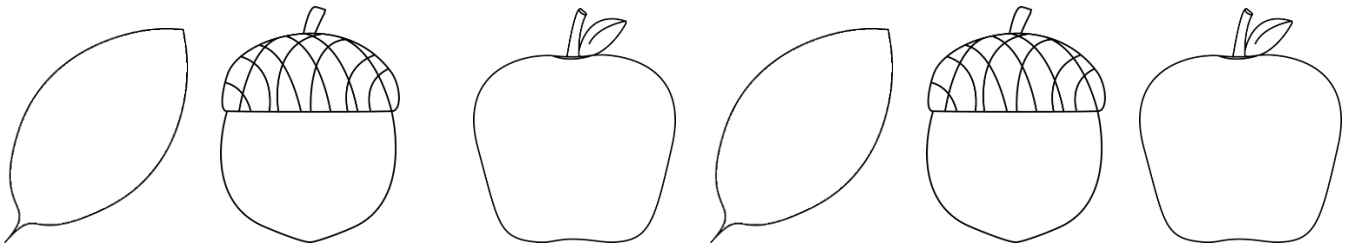

squarehead TEACHERS
WE are TEACHERS
www.weareteachers.com